Be able to recognize whether a vertebra is cervical (C1-C7), thoracic (T1-T12), or lumbar (L1-L5), and be able to recognize atlas and axis

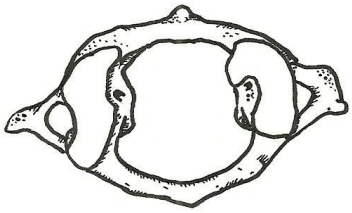

C1-Atlas-superior view
Atlas

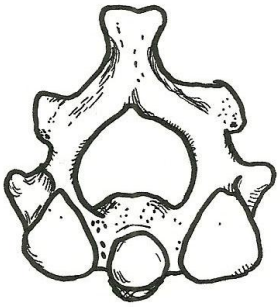

C2-Axis-superior view
Axis

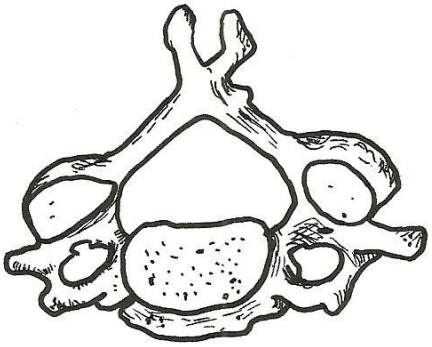

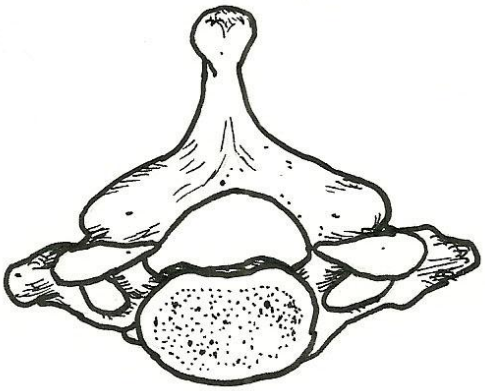

Cervical Vertebra (C5 + C7) superior views
- body
- pedicle
- lamina
- vertebral foramen
- transverse process
- transverse foramen
- spinous process

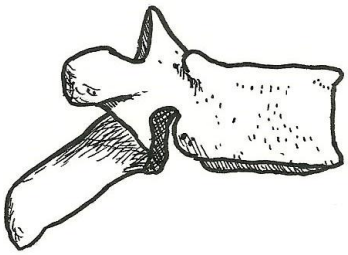

Thoracic Vertebra (T7) lateral view (of 1 and of 2)
- body
- pedicle
- transverse process
- spinous process
- superior articular process
- inferior articular process
- intervertebral foramen (between 2)

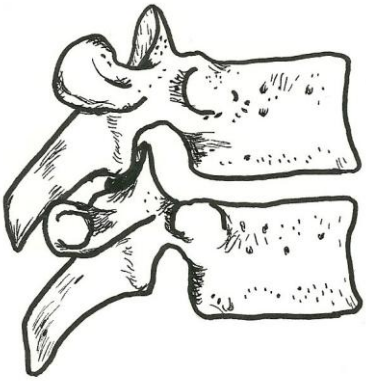

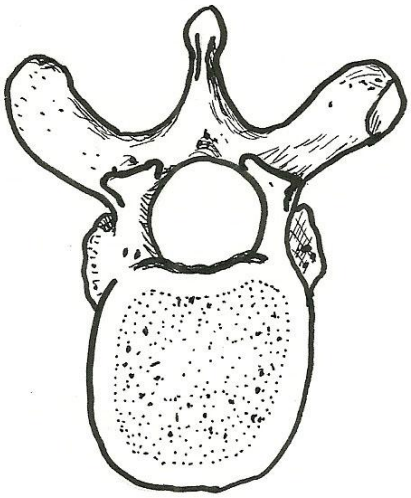

superior view
- body
- pedicle
- lamina
- vertebral foramen
- transverse process
- spinous process
- superior articular process